Terms of Use

Copyright © Lianna K. Avakyan All Rights Reserved

This book may not be reproduced or copied except for the one classroom use of the original purchaser. If you would like to share the contents of this book with another person, please purchase an additional copy for each recipient. Otherwise, please direct them to www.edukidss.com or https://www.teacherspayteachers.com/Store/Lianna-Avakyan where this book and other titles are available for purchase or as a freebie. I work countless hours creating these resources Copying any part of this product and placing it on the internet in ANY form is strictly forbidden and is a violation of the Digital Millennium Copyright Act (DMCA). These items will be located by Google and tracked back to the publishing site.

Thank You so Much for Your Cooperation and Understanding.

Make sure to check these activities below.

www.edukidss.com

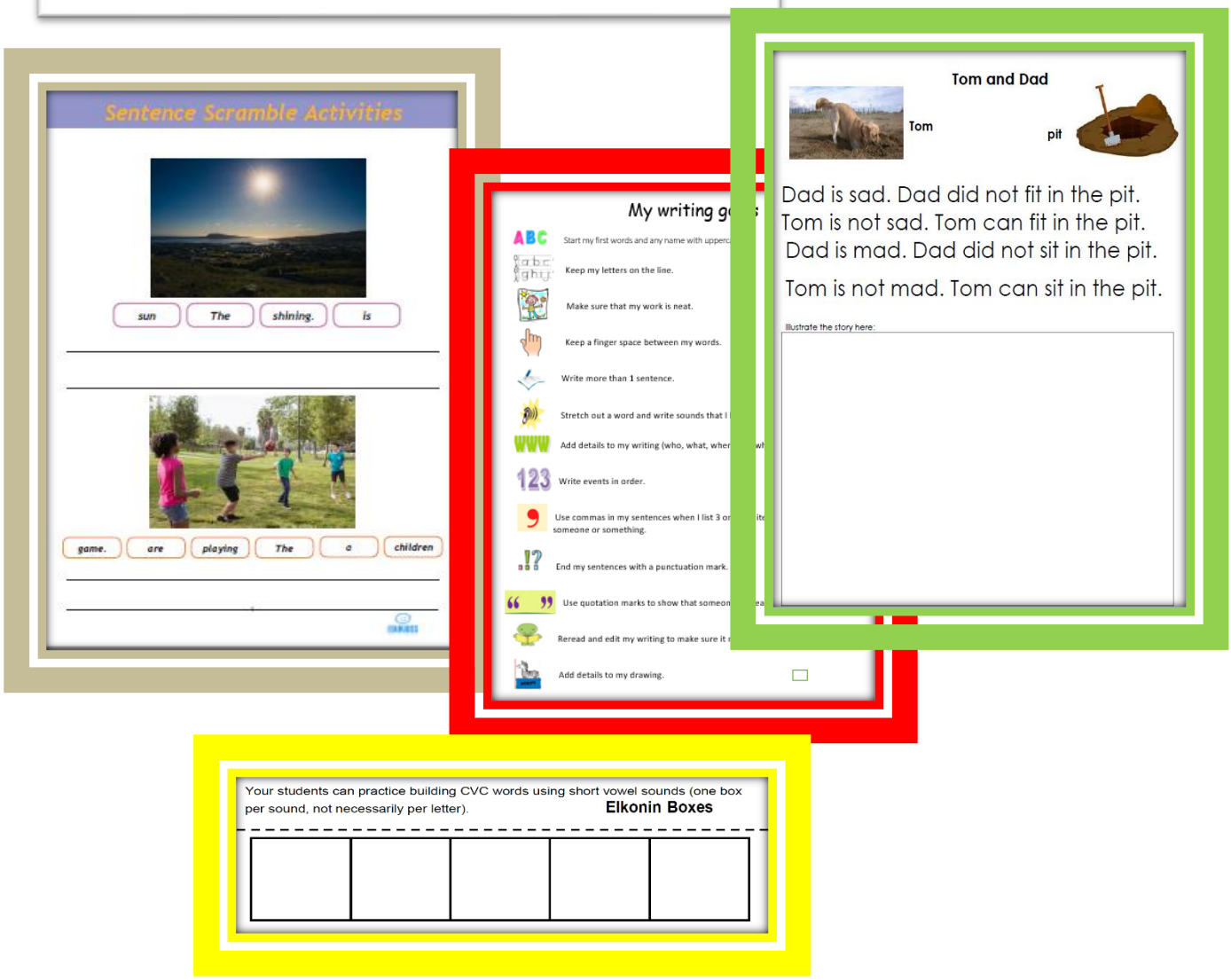

Tell the Time: Hour and Half Hour

Edukidss.com

Write the time shown on each clock.

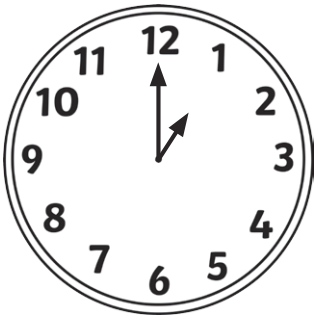

_____ o'clock

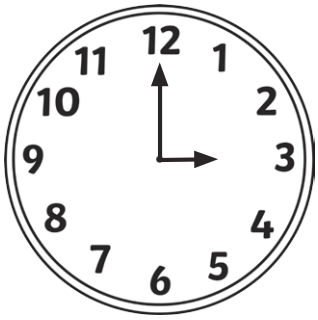

_____ o'clock

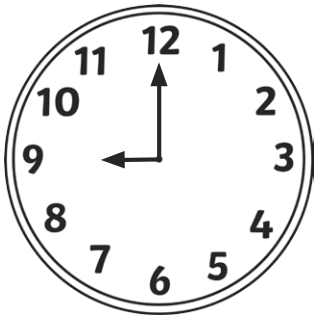

_____ o'clock

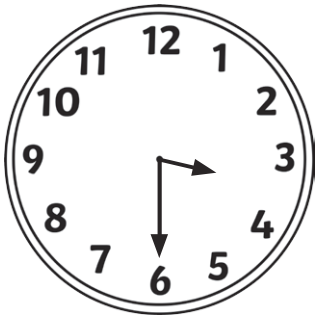

half past _____

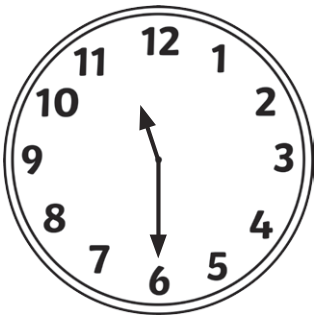

half past _____

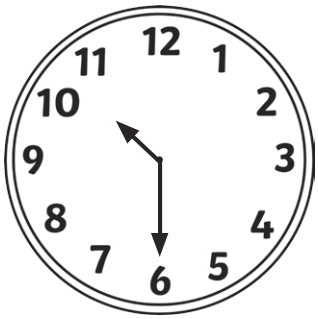

half past _____

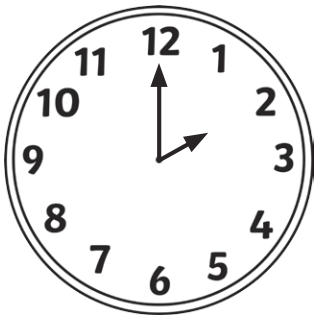

_____ o'clock

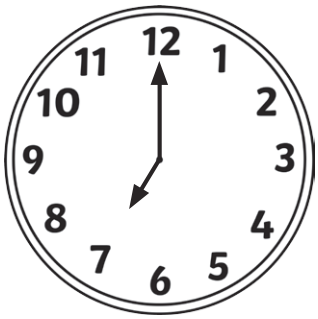

_____ o'clock

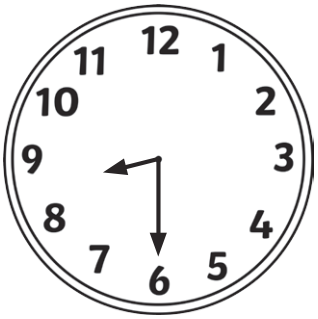

half past _____

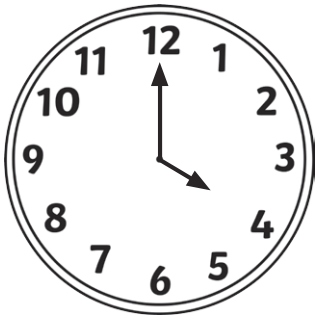

_____ o'clock

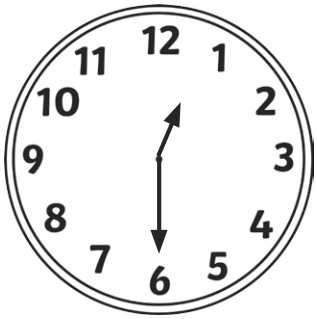

half past _____

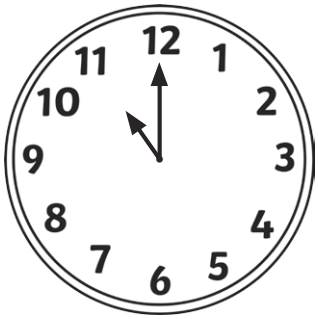

_____ o'clock

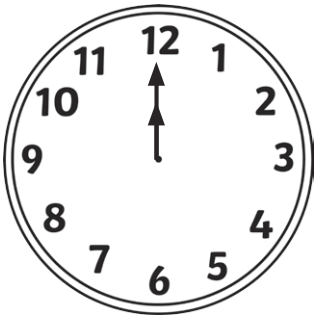

_____ o'clock

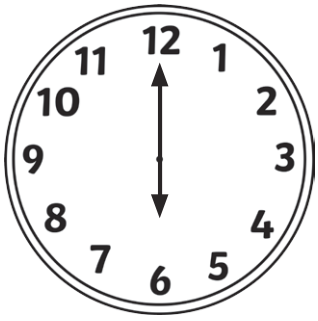

_____ o'clock

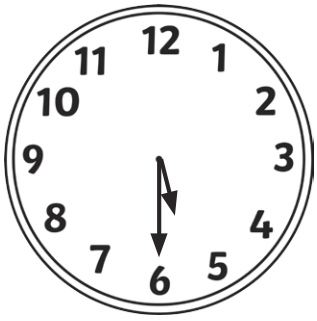

half past _____

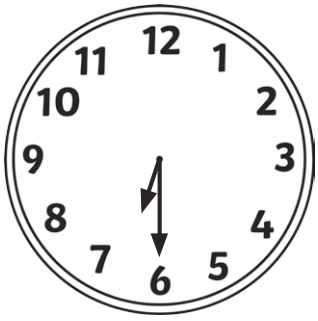

half past _____

Tell the Time: Hour and Half Hour

Edukidss.com

Draw the time on each clock.

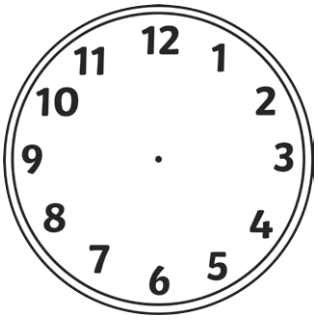

10:00

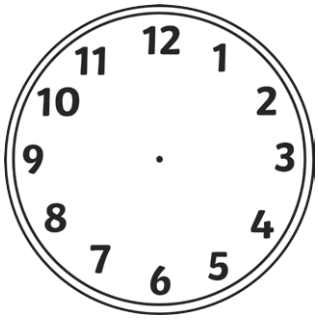

12:00

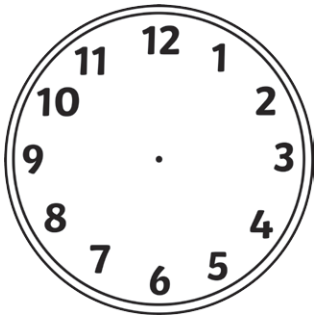

9:30

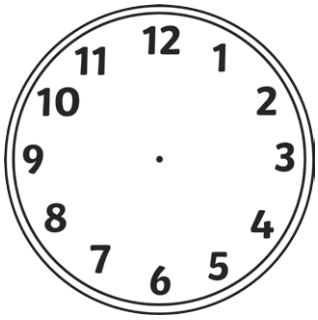

1:00

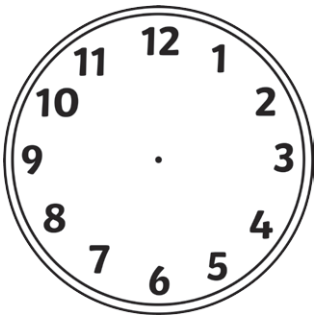

2:30

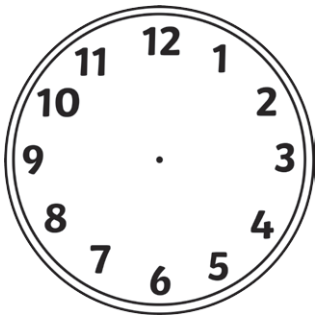

7:00

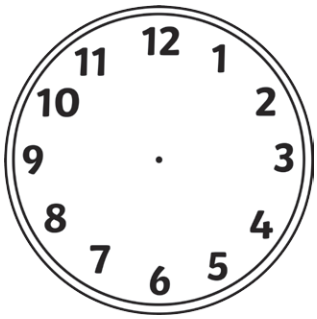

8:00

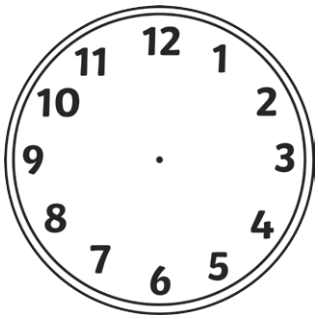

11:30

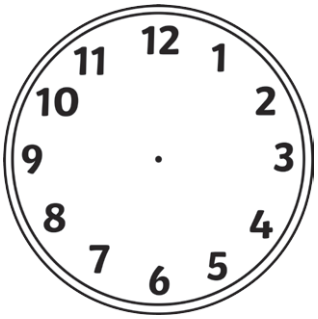

5:30

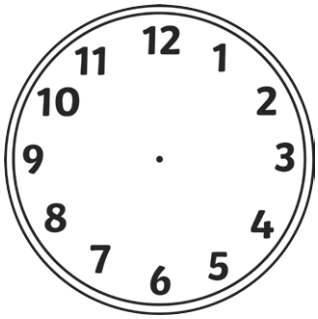

7:30

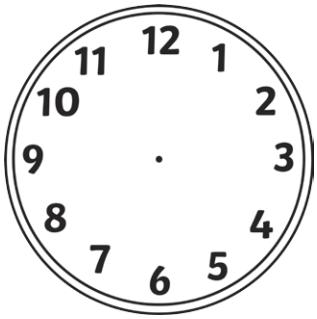

6:00

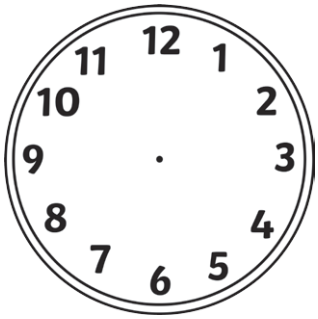

3:00

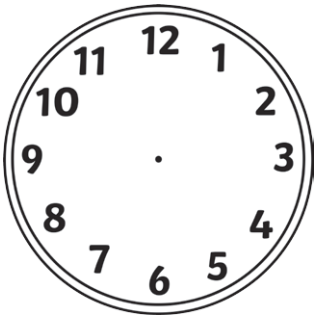

4:30

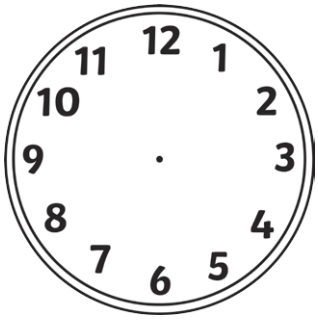

12:30

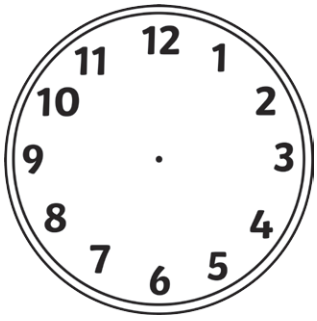

3:30

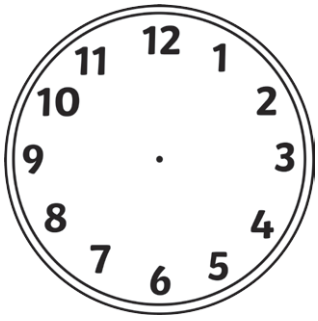

4:00

Tell the Time: Writing the Time

Edukidss.com

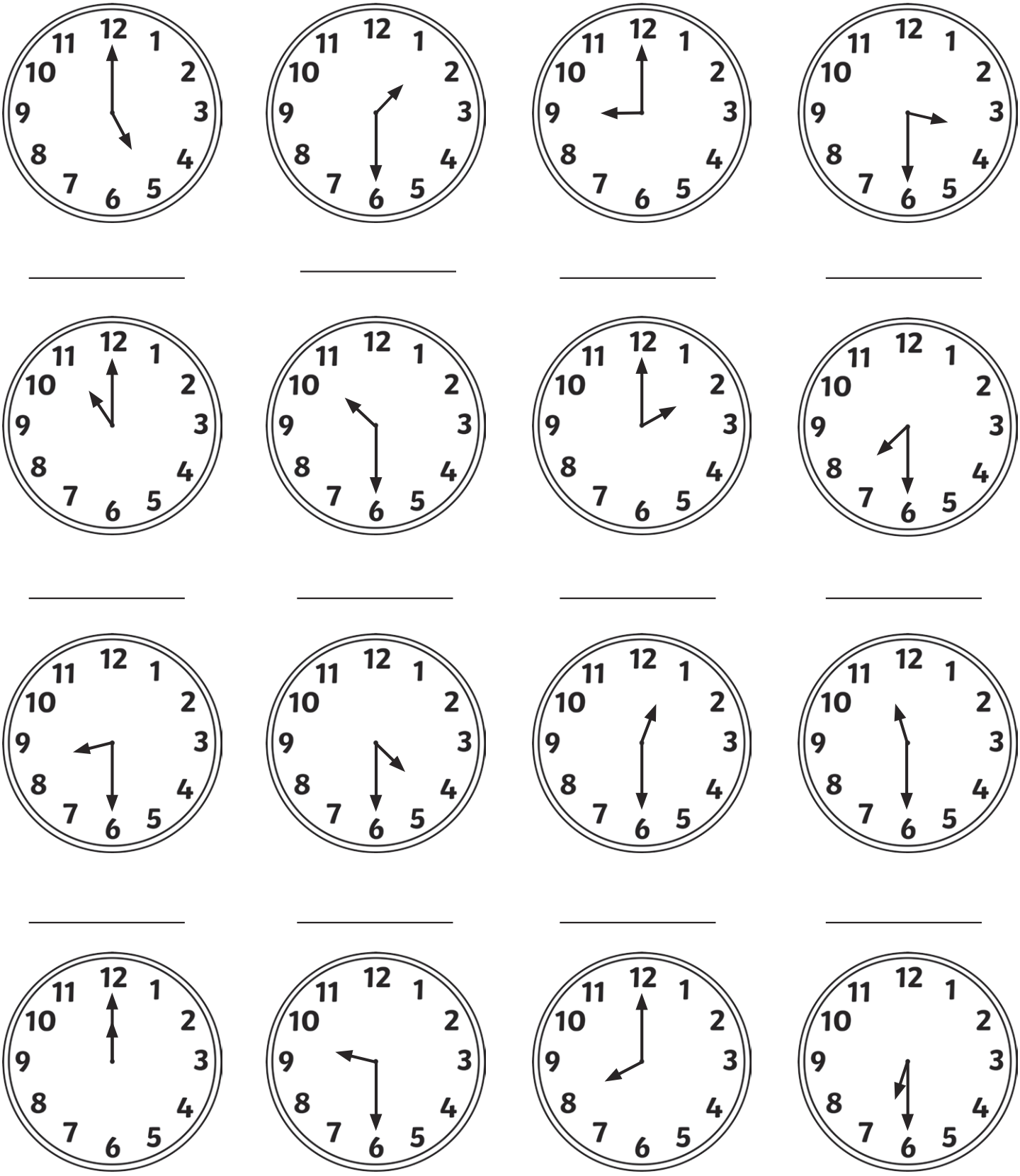

Write the time shown on each clock.

Tell the Time: Drawing the Time

Edukidss.com

Draw the time on each clock.

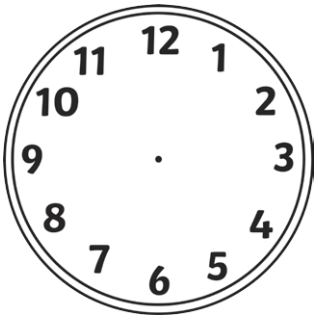

10:30

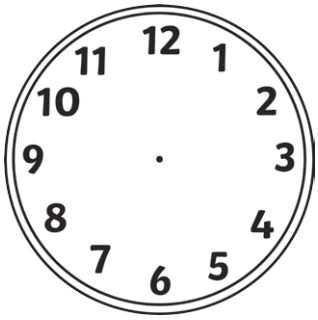

12:00

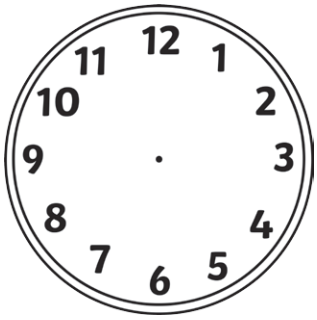

9:30

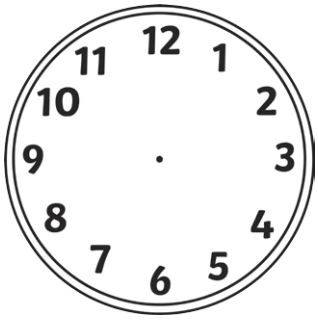

1:30

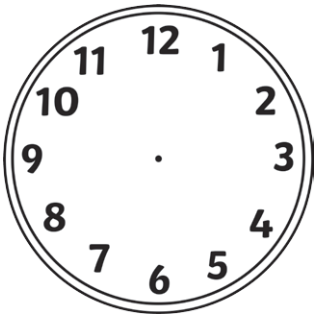

2:30

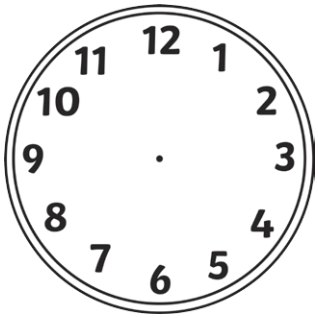

7:00

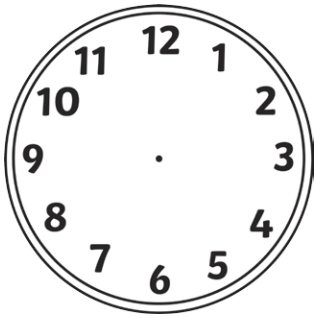

8:30

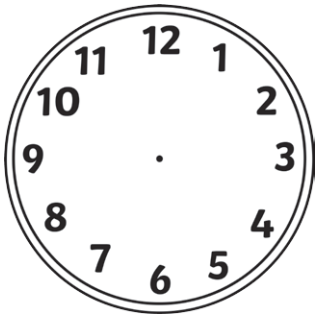

11:00

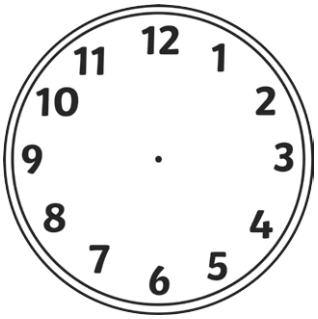

5:30

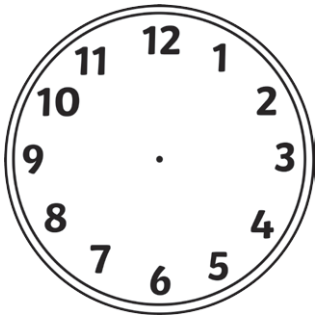

7:30

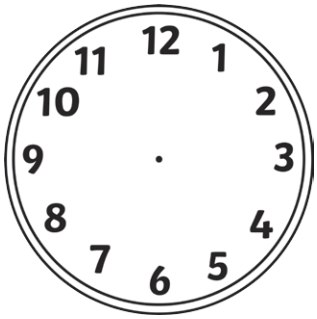

6:30

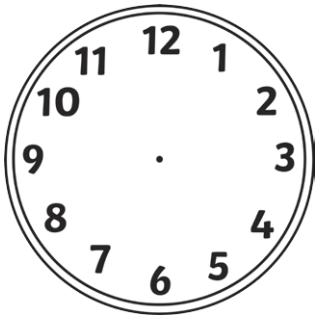

3:00

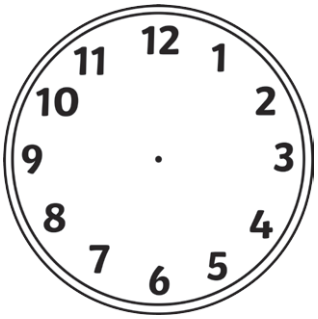

4:30

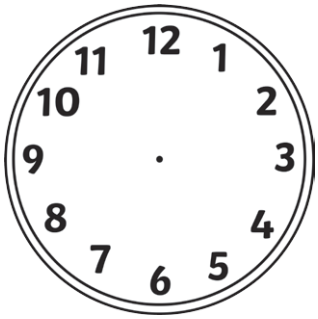

12:30

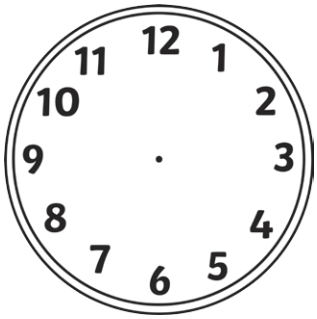

3:30

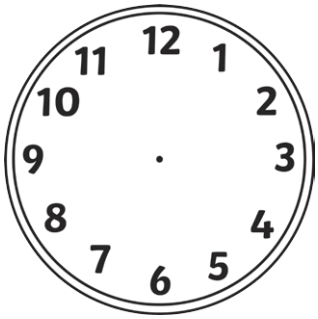

4:00

Tell the Time: Writing the Time

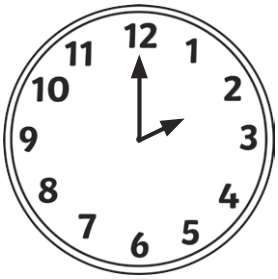

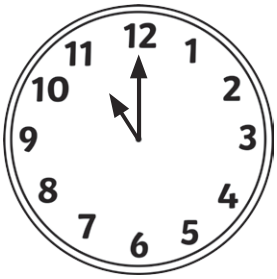

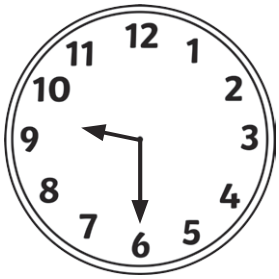

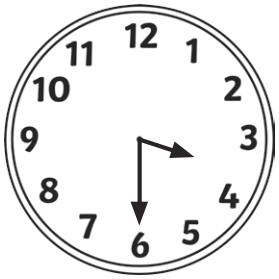

Write the time that is **1 hour after** the time on each clock. Edukidss.com

_____ _____ _____ _____

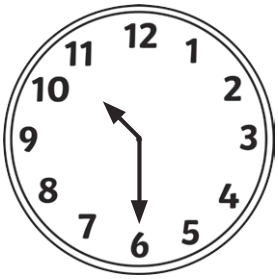

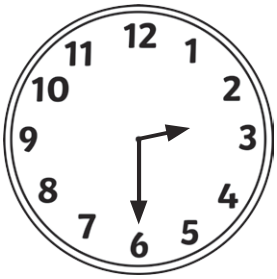

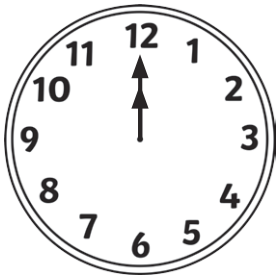

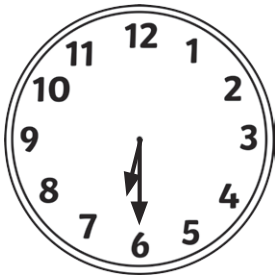

Write the time that is **1 hour before** the time on each clock.

_____ _____ _____ _____

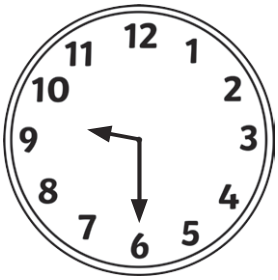

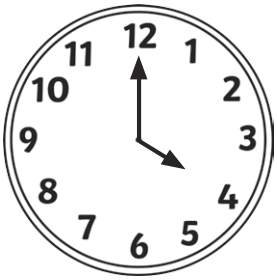

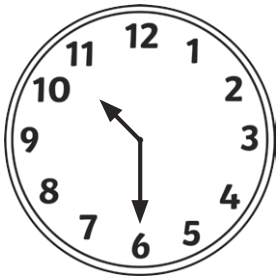

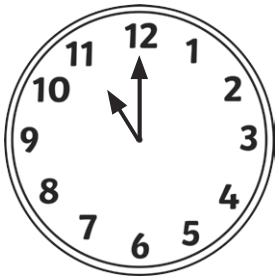

Write the time that is **half an hour after** the time on each clock.

_____ _____ _____ _____

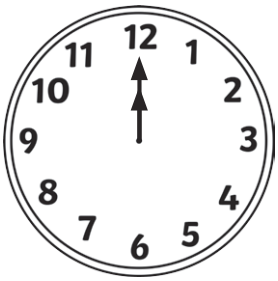

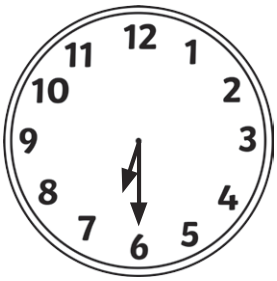

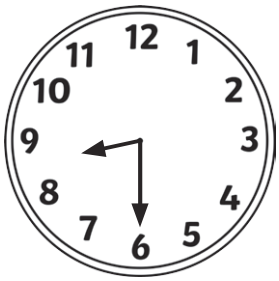

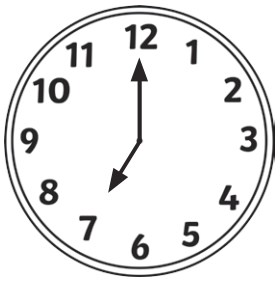

Write the time that is **half an hour before** the time on each clock.

_____ _____ _____ _____

Tell the Time: Drawing the Time

Edukidss.com

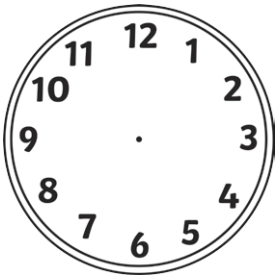

Draw the time on each clock that is **1 hour after** the given time.

10:30

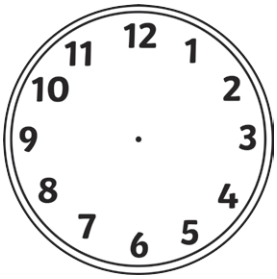

12:30

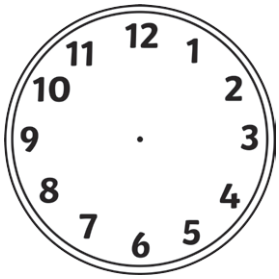

9:00

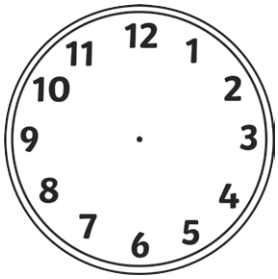

11:00

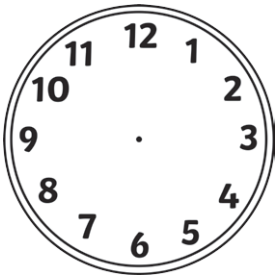

Draw the time on each clock that is **1 hour before** the given time.

2:30

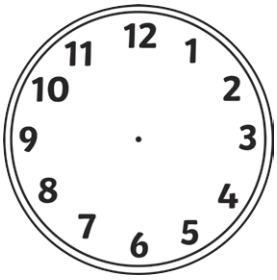

4:30

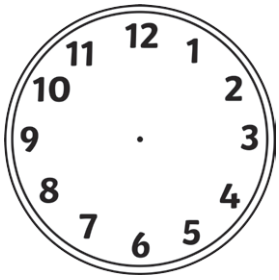

8:00

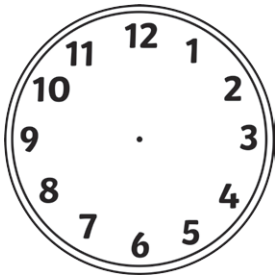

1:30

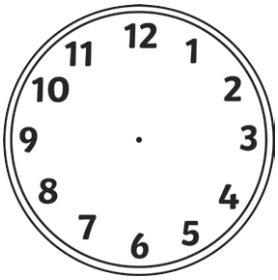

Draw the time on each clock that is **half an hour after** the given time.

5:30

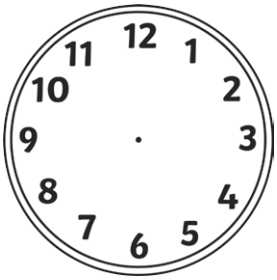

6:00

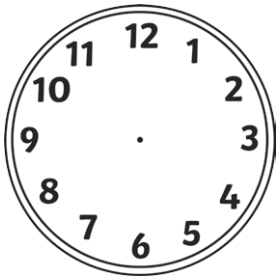

11:00

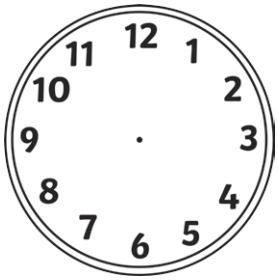

12:00

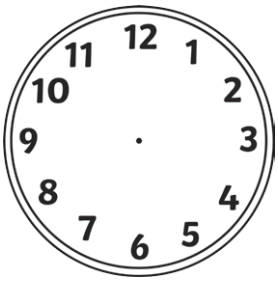

Draw the time on each clock that is **half an hour before** the given time.

4:30

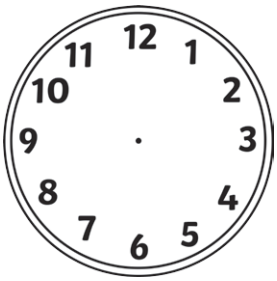

12:00

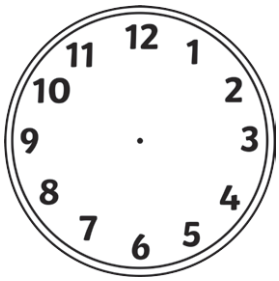

3:00

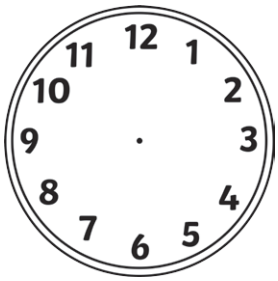

4:00